Quality Education, My Responsibility
Plot 77 Suwara Road, Naguru Go-down, P.O Box 40163, Kampala
Tel: +256393112815/+256393518443, Email: uwezo.uganda@twaweza.org www.twaweza.org|www.uwezo.net

UWEZO LEARNING ASSESSMENT ADAPTED TO REFUGEE CONTEXTS 2017

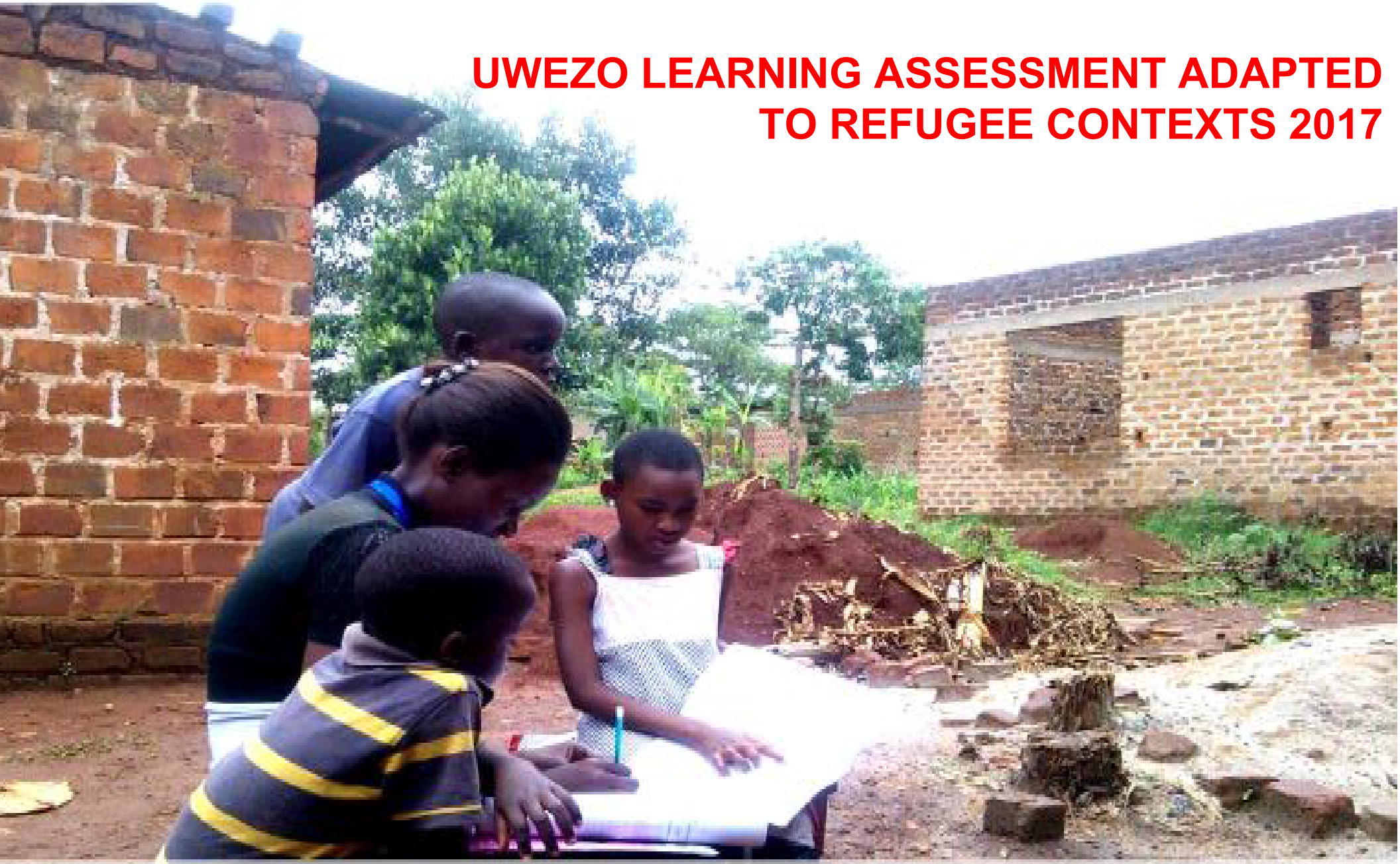

Assessment Pack – Literacy & Numeracy

ASSESSMENT BOOKLET

INSTRUCTIONS TO THE VOLUNTEER.

- This booklet contains 3 Assessment samples indicated as Sample -1, Sample -2 and Sample -3 for English and Numeracy.
- Administer the assessment to all children aged 6 - 16 years.

- Only administer one sample to each child.
- The other samples are there to be administered in case a household has more than one child.

- Tick the highest level the child can do in the assessment booklet

- Remember Only children who read the **STORY** should do the comprehension questions.

Remember:

- Let the child hold the assessment booklet
- Let the child sit comfortably
- Give the child a second chance in case the child does not do well in the first attempt
- Listen carefully without interruption
- Be patient with the child

Uwezo Reading Assessment

SAMPLE-1

1. Letter

p r e
u v
f g
i n d

Ask the child to read/sound out any 5 letters given in the box. The child must at least get 4 letters correct.

2. Word

bag come get
cow pull dance
hear man door
lion

Ask the child to read out any 5 words given in the box. The child must get at least 4 words correct

Paragraph

Paragraph one

It is nine in the morning. It is time for games. Children are running around the field. The teacher is running with them.

Paragraph two

Bob has bought nine pencils. He has only four children. Each child will get two pencils. He will remain with one pencil.

Ask the child to read any of the two paragraphs. If the child reads the paragraph fluently without making more than 2 mistakes, then move to the story level.

4. Story

The clever bird

I wrote a good story today. It was about a hungry lion. It wanted some food to eat. It went to hunt in the forest. It got a small clever bird. The bird started to cry.

It asked the lion to listen to one song. Our friend allowed it to sing. It sang with a good voice. Its sweet music made him fall asleep. It laughed and flew away. The lion woke up but the little thing had gone.

Questions:

1. Who cried in the story?
2. Why did the lion go to hunt?

The child must read the story fluently and without making more than 4 mistakes. After the child has read the story correctly, then ask the comprehension questions.

SAMPLE - 1

Uwezo Numeracy Assessment

- Let the child attempt any Five sets and match with the number
- At least Four pairs must be correct to move to NUMBER RECOGNITION

1. Count and Match

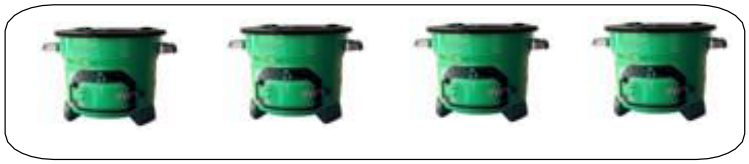

2

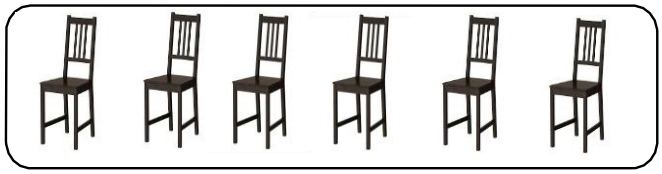

0

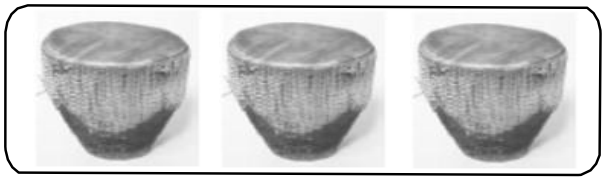

4

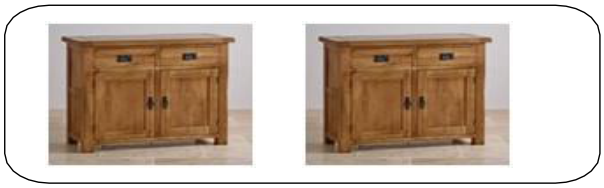

6

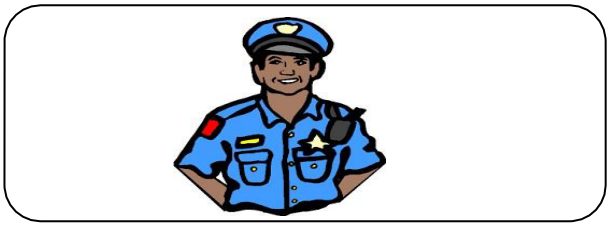

5

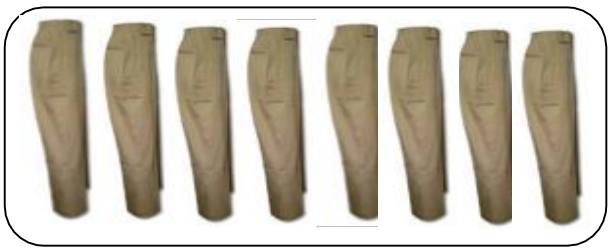

3

1

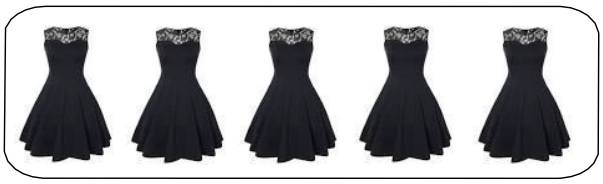

8

SAMPLE - 1

Uwezo Numeracy Assessment

2. Number recognition 10 - 99

22	19
78	62
80	47
54	91

Ask the child to recognize any 5 numbers. At least 4 must be correct.

3. Addition

31 + 14 = ___	54 + 20 = ___
72 + 11 = ___	35 + 41 = ___
86 + 12 = ___	45 + 12 = ___

Ask the child to do any 3 addition problems. At least 2 must be correct

4. Subtraction

33 - 21 = ___	47 - 13 = ___
58 - 36 = ___	84 - 40 = ___
65 - 23 = ___	99 - 66 = ___

Ask the child to do any 3 subtraction problems. At least 2 must be correct

5. Multiplication

3 x 1= ___ 4 x 5 = ___

5 x 5 = ___ 4 x 7 = ___

2 x 9 = ___ 3 x 8 = ___

Ask the child to do any 3 multiplication problems. At least 2 must be correct

6. Division

6 ÷ 2 = ___ 3 ÷ 3 = ___

22 ÷ 2 = ___ 16 ÷ 2 = ___

18 ÷ 3= ___ 6 ÷ 3 = ___

Ask the child to do any 3 division problems. At least 2 must be correct

7. Ethno Math

- Ask the child to do all 2 questions of Ethno math
- Questions maybe asked and responded to in any language that the child understands.

1. The cost of 1 piece of soap is 500 shillings. A cost of a comb is 400 shillings. What is the cost of a piece of soap and a comb altogether?

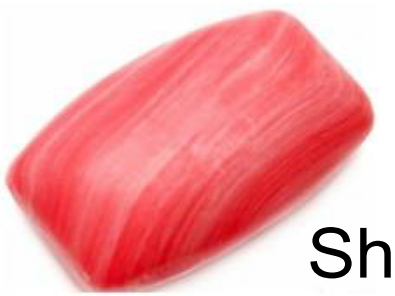

Sh.500

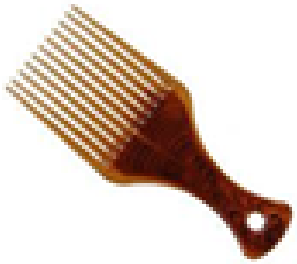

Sh.400

2. A man had 36 eggs. He gave 14 eggs to his grandson. How many eggs did he remain with?

Uwezo Reading Assessment

SAMPLE -2

1. Letter

o m k

t r b

u

s y d

Ask the child to read/sound out any 5 letters given in the box. The child must at least get 4 letters correct.

2. Word

one bat work

read open

desk

key sleep

lion add

Ask the child to read out any 5 words given in the box. The child must get at least 4 words correct

Paragraph

Paragraph one

Mark lives near Lake Edward. Mark likes fishing during weekends. He likes fishing with his friends. Today the friends did not go.

John is a rich young farmer. He grows many crops. John is in his coffee garden. It is time for planting coffee.

Ask the child to read any of the two paragraphs. If the child reads the paragraph fluently without making more than 2 mistakes, then move to the story level.

4. Story

The Sun and the Moon

The sun and the moon are good friends. The sun shines during day time. The moon appears at night. Today the moon came out during day time. It covered part of the sun. Day time changed into darkness.

Birds started singing on trees. We thought this was end of life. The sun was not seen for some time. It was seen again after thirty minutes. Children were happy to see light again. My sister left her hiding place.

Questions:

1. When does the moon always appear?
2. Why were the children happy?

The child must read the story fluently and without making more than 4 mistakes. After the child has read the story correctly, then ask the comprehension questions.

Uwezo Numeracy Assessment

- Let the child attempt any Five sets and match with the number
- At least Four pairs must be correct to move to NUMBER RECOGNITION

SAMPLE-2

1. Count and Match

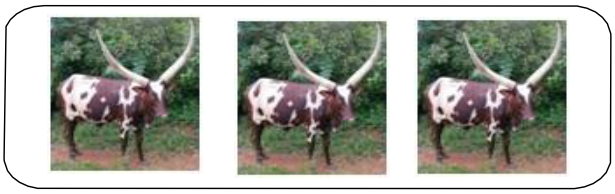

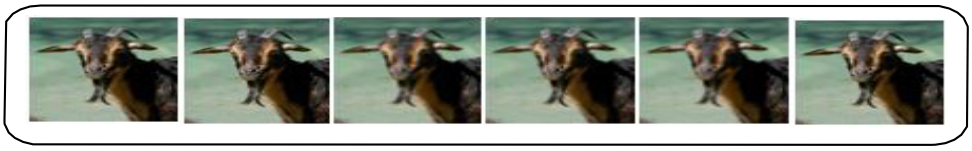

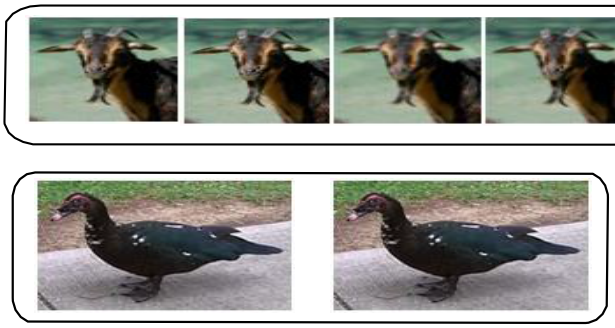

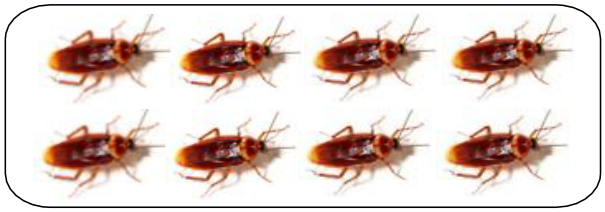

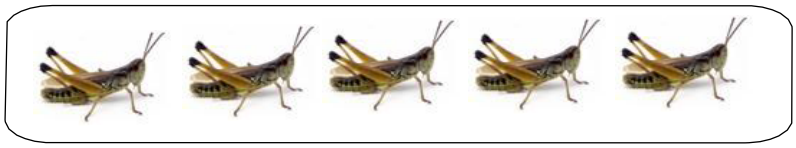

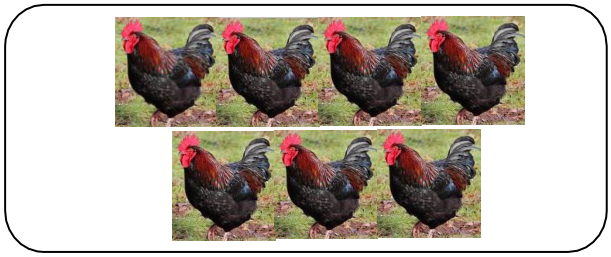

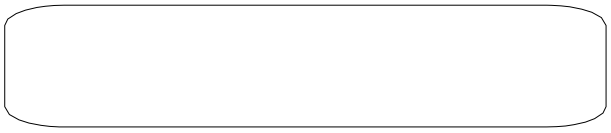

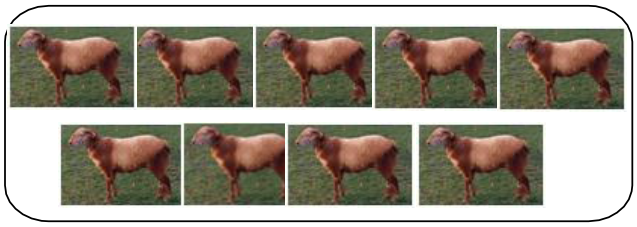

2

8

3

6

9

0

5

7

SAMPLE - 2

Uwezo Numeracy Assessment

2. Number recognition 10 - 99

41	55
86	25
64	39
14	93

Ask the child to recognize any 5 numbers. At least 4 must be correct.

3. Addition

42 + 13 = ____	63 + 21 = ____
32 + 45 = ____	70 + 26 = ____
58 + 10 = ____	22 + 77 = ____

Ask the child to do any 3 addition problems. At least 2 must be correct

4. Subtraction

43 - 31 = ____	66 - 24 = ____
78 - 10 = ____	59 - 45 = ____
87 - 53 = ____	98 - 67 = ____

Ask the child to do any 3 subtraction problems. At least 2 must be correct

5. Multiplication

2 x 5= ___ 3 x 7= ___

3 x 6= ___ 2 x 3= ___

4 x 9= ___ 5 x 8= ___

Ask the child to do any 3 multplication problems. At least 2 must be correct

6. Division

2 ÷ 2= ___ 15 ÷ 3= ___

24 ÷ 2= ___ 9 ÷ 3= ___

8 ÷ 2= ___ 12 ÷ 3 = ___

Ask the child to do any 3 division problems. At least 2 must be correct

7. Ethno Math

- Ask the child to do all 2 questions of Ethno math
- Questions maybe asked and responded to in any language that the child understands.

1. A boy bought a mango for shillings 300, a banana for shillings 200. How much money did he spend altogether?

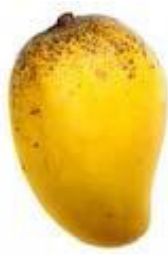

Sh. 300

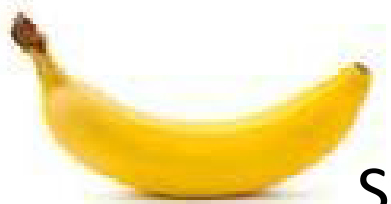

Sh. 200

2. A boy had 26 hens. He sold 12 hens. How many hens did he remain with?

Uwezo Reading Assessment

SAMPLE -3

1. Letter

c m g

s w a

h

b o d

Ask the child to rea d / sound out any 5 letters given in t he box.The child must at least get 4 letters correct.

2. Word

tin song leaf

cup coin

sit

eat bad

open visit

Ask the child to read out any 5 words given in the box. The child must get at least 4 words correct

Paragraph

Paragraph one

Daudi goes to the market. He goes with his brother Dan. He buys his brother toy cars. They play with his friend Rose.

Paragraph two

Musa has two big mangoes. Jane has three apples. John has four big oranges. Fruits make children big and strong.

Ask the child to read any of the two paragraphs. If the child reads the paragraph fluently without making more than 2 mistakes, then move to the story level.

4. Story

Third term holiday

The third term ends on Friday. First term will open in January next year. I will visit my uncle Tom. He lives in Kampala city. Uncle has a son called John. John will have a wedding this holiday.

Mary is going to be the flower girl. Jane will also be with her. There will be a lot to eat and drink. People will dance all night. It will be a good holiday. I am going to enjoy it.

Questions:

1. Where does the uncle live?

2. Why will there be a lot to drink and eat?

The child must read the story fluently and without making more than 4 mistakes. After the child has read the story correctly, then ask the comprehension questions.

Uwezo Numeracy Assessment

- Let the child attempt any Five sets and match with the number
- At least Four pairs must be correct to move to NUMBER RECOGNITION

SAMPLE-3

1.

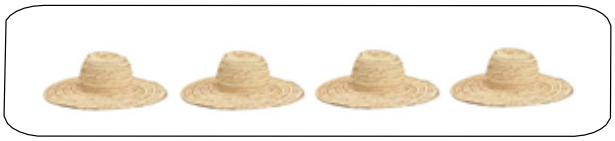

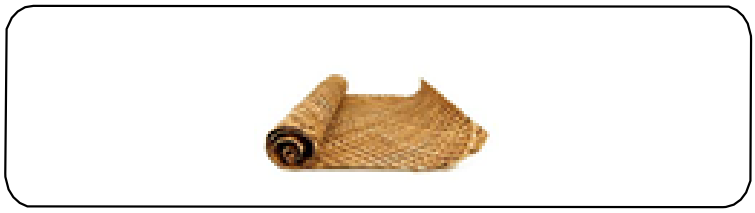

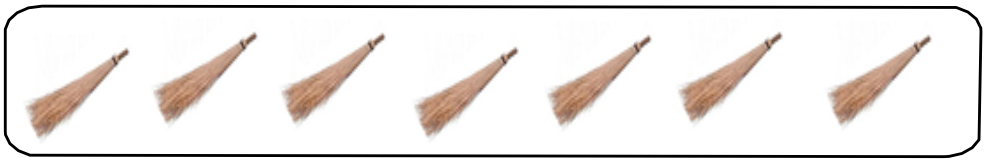

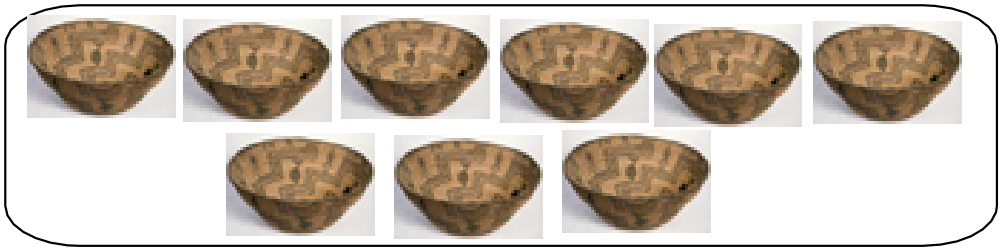

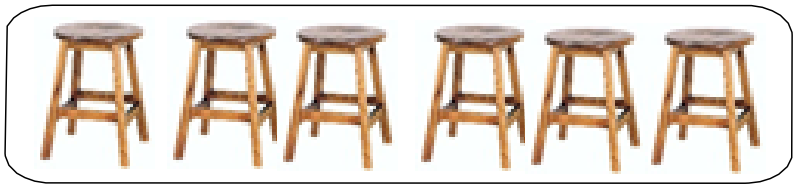

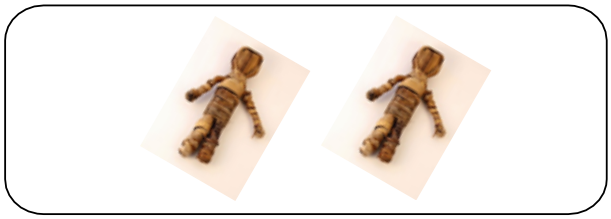

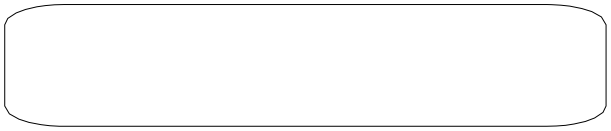

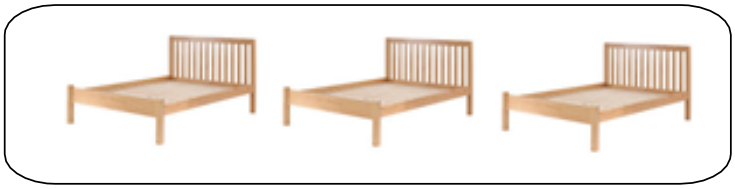

Count and Match

6

2

0

3

1

4

7

9

SAMPLE - 3

Uwezo Numeracy Assessment

2. Number recognition 10 - 99

41	93
59	25
18	67
72	93

Ask the child to recognize any 5 numbers. At least 4 must be correct.

3. Addition

12 + 16 = ____	22 + 25 = ____
37 + 31 = ____	43 + 55 = ____
52 + 47 = ____	65 + 30 = ____

Ask the child to do any 3 addition problems. At least 2 must be correct

4. Subtraction

21 - 11 = ____	36 - 24 = ____
48 - 35 = ____	58 - 48 = ____
69 - 57 = ____	72 - 32 = ____

Ask the child to do any 3 subtraction problems. At least 2 must be correct

5. Multiplication

4 x 1= ___ 5 x 9= ___

3 x 8= ___ 2 x 6= ___

2 x 7= ___ 4 x 4= ___

Ask the child to do any 3 multiplication problems. At least 2 must be correct

6. Division

9 ÷ 3= ___ 4 ÷ 2= ___

16 ÷ 2= ___ 3 ÷ 3= ___

22 ÷ 2= ___ 12 ÷ 3 = ___

Ask the child to do any 3 division problems. At least 2 must be correct

7. Ethno Math

- Ask the child to do all 2 questions of Ethno math
- Questions maybe asked and responded to in any language that the child understands.

1. Look at the list below. How much money would you spend altogether if you buy a comb and a piece of soap?
2. A tailor had 28 dresses. He sold 13 dresses. How many dresses remained?

Items	Cost
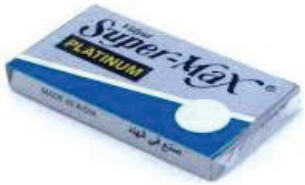	Sh. 100
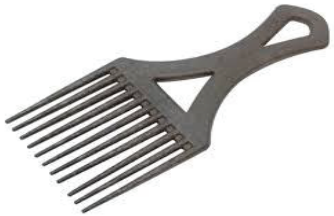	Sh. 400
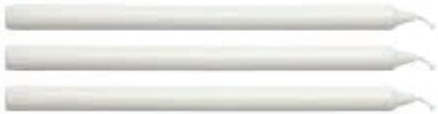	Sh. 200 each
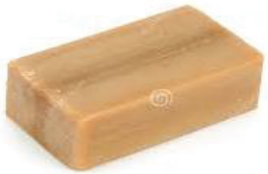	Sh. 500
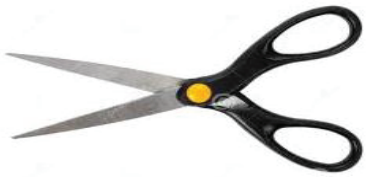	Sh. 500

Bonus Question

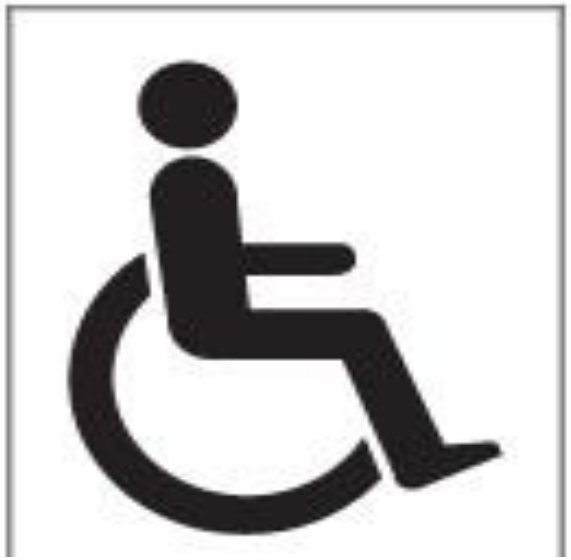

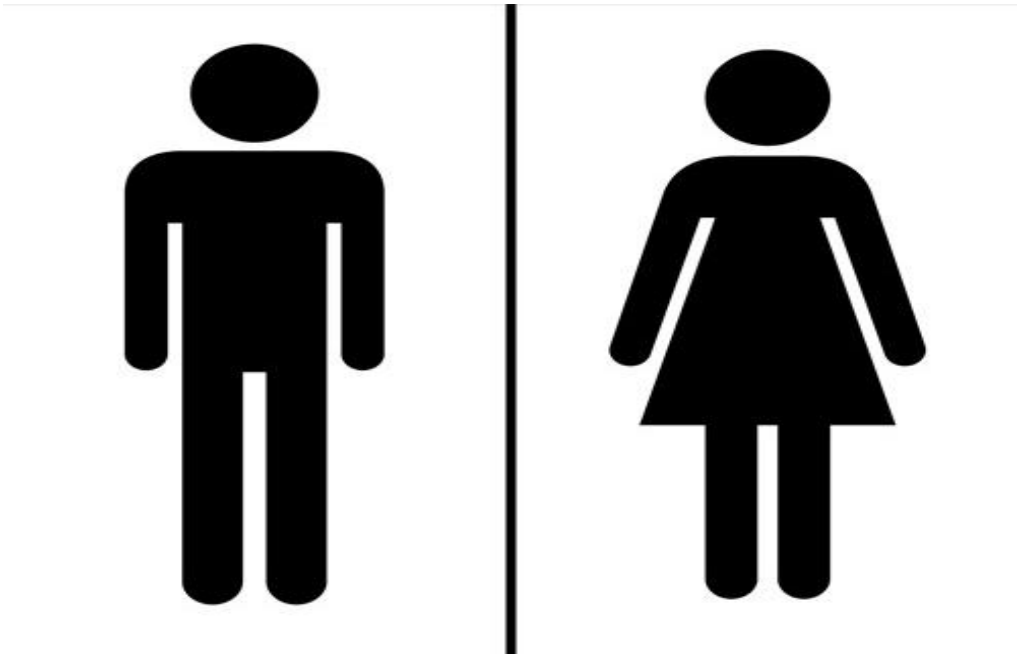

If you found these pictures on toilet doors, where would you go if you're:

Q1- a girl

Q2- a boy

Q3- a child with a physical disability?